Name:

Date:

O'clock and Half Past (1)

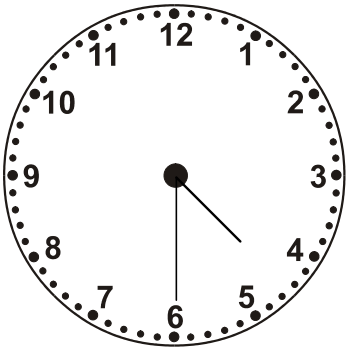

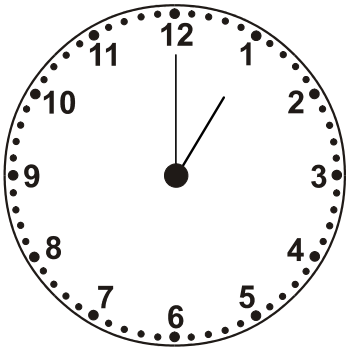

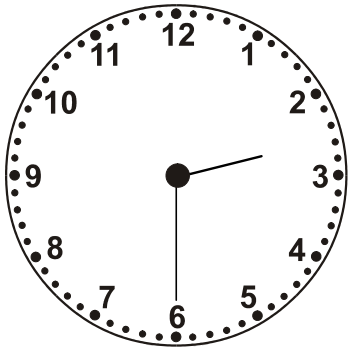

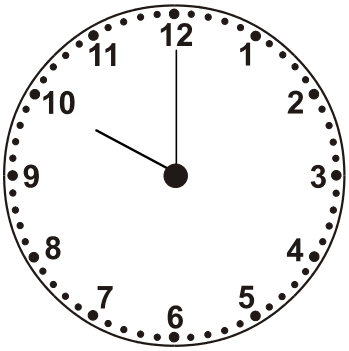

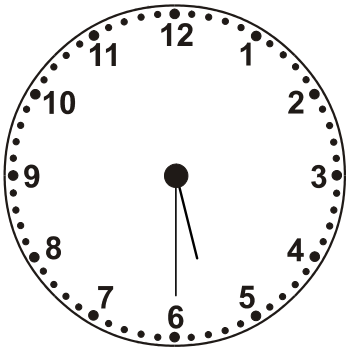

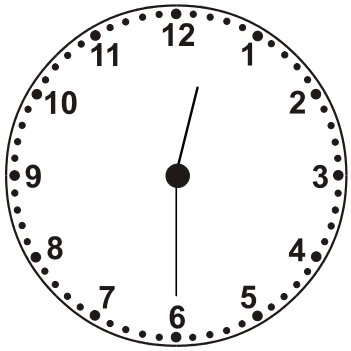

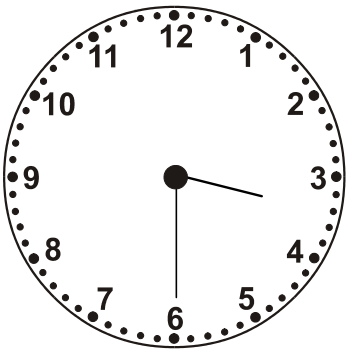

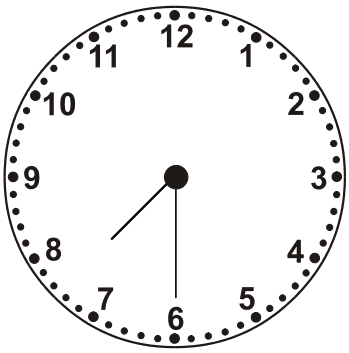

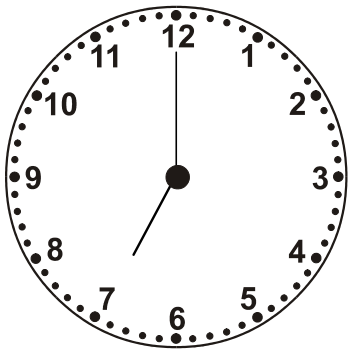

Write the time shown on each clock.

For educational use only.