Name:

Date:

Quarter Hours (4)

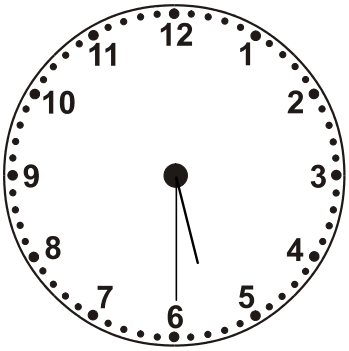

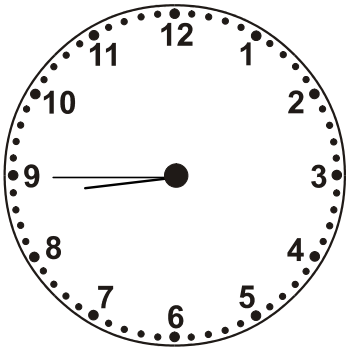

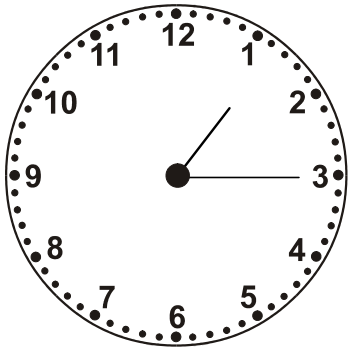

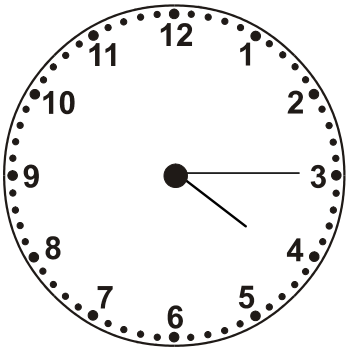

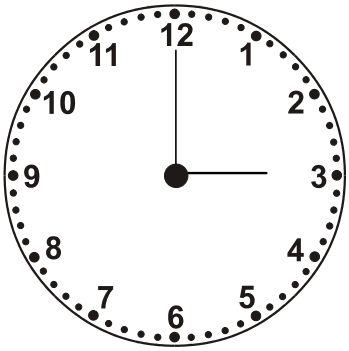

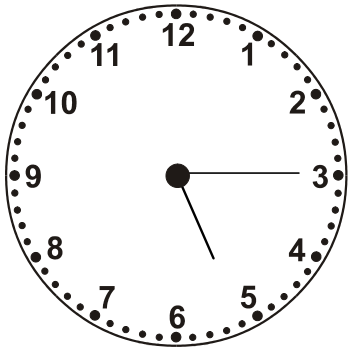

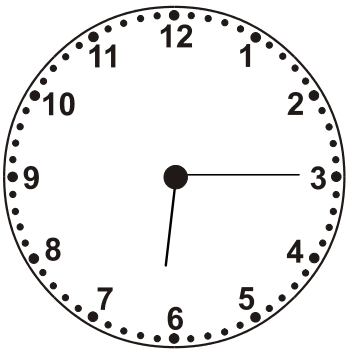

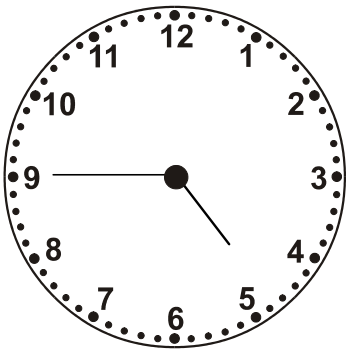

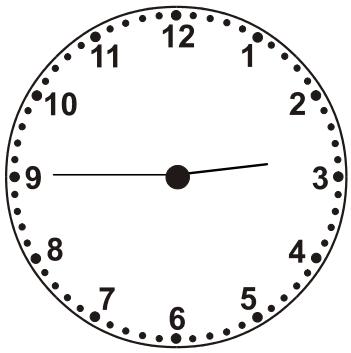

Write the time shown on each clock.

For educational use only.