Push or Pull?

Name: **Date:**

- *Write whether each picture shows a "push" or a "pull".*

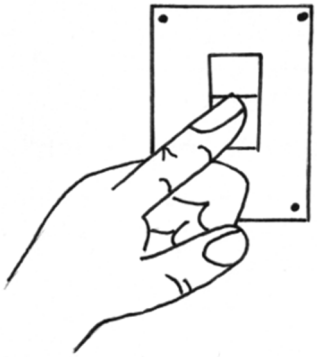	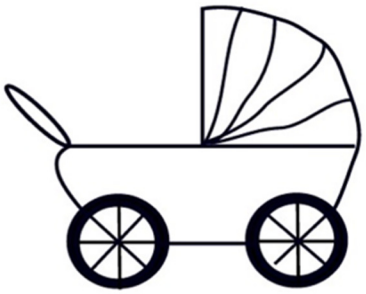	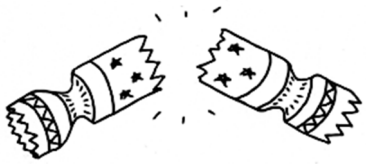
____	____	____
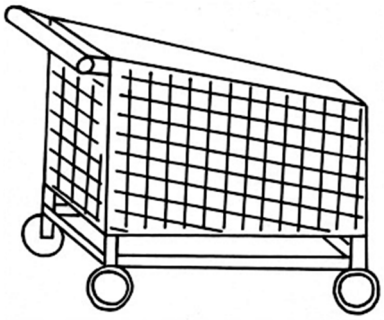	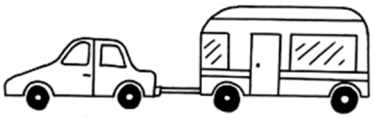	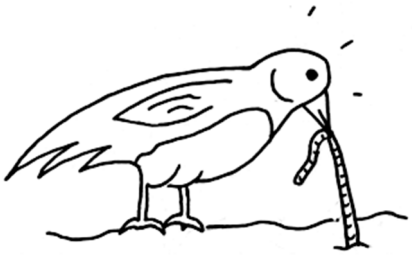
____	____	____

- *Draw another "push" and "pull" picture.*

push	pull

I know that pushes and pulls are both forces. I can tell the difference between a 'pushing' and a 'pulling' force.				

© www.firstschoolyears.com For non-commercial, educational use only.